Soroban Practice 5: Subtracting numbers

Try the example sums on your own soroban. Do your answers match the soroban picture? Use your soroban to answer questions 1 – 8.

3 - 1 = 2

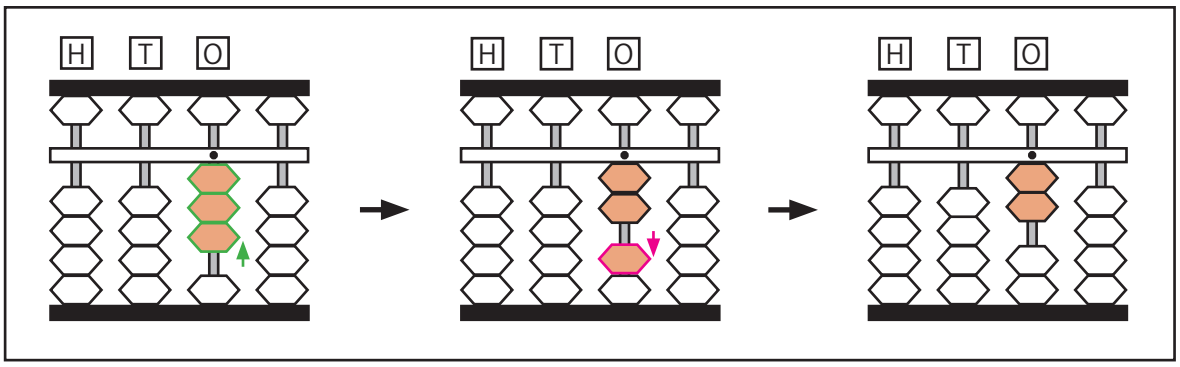

19 -

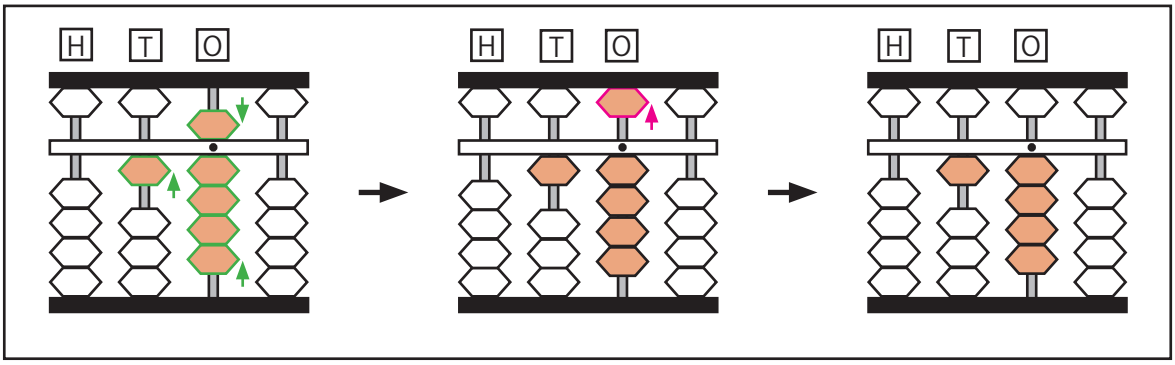

5 = 14

83 -

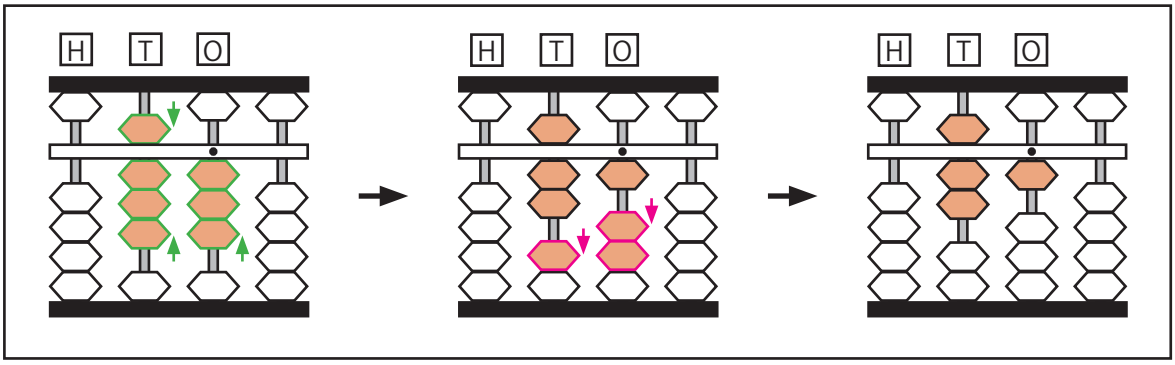

12 = 71

Your turn to try!

1) 4 - 2 =
2) 6 - 5 =
3) 9 - 3 = 6
4) 62 - 11 =
5) 94 - 21 =
6) 49 - 35 =
7) 27 - 11 =
8) 78 - 26 =

Soroban Practice 5

Use your soroban to do the sum, then circle the soroban picture which shows the correct answer.

43 - 22 =

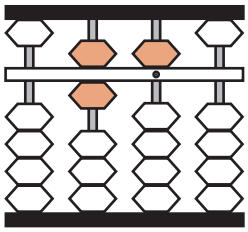
a

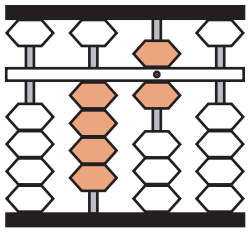
b

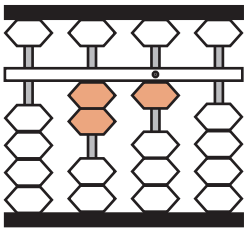
c

84 - 30 =

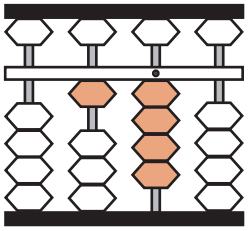
a

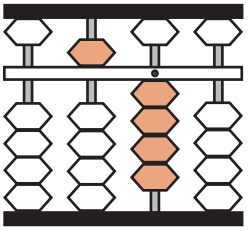
b

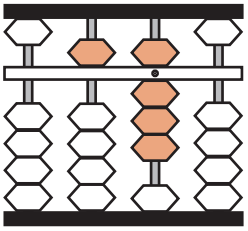
c

99 - 47 =

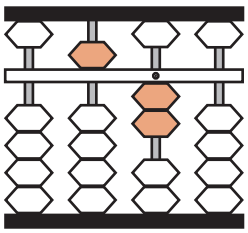
a

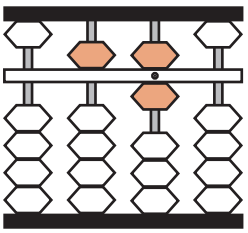
b

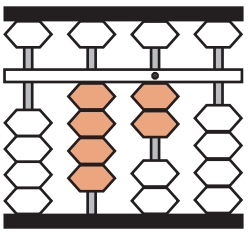
c

26 - 11 =

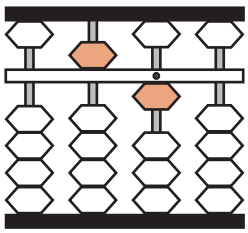
a

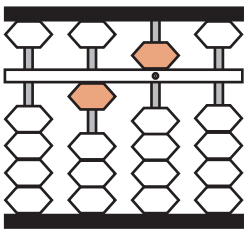
b

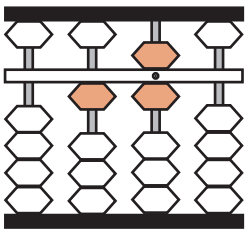
c

69 - 17

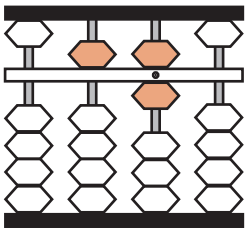
a

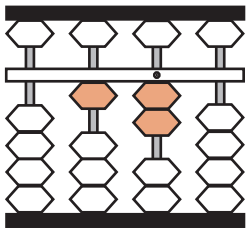
b

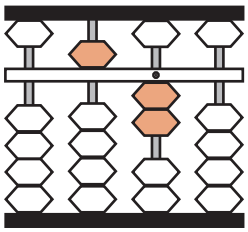
c