Soroban Practice 4b: Adding numbers above 10 (Ones + Tens)

Try the example sums on your own soroban. Do your answers match the soroban picture? Use your soroban to answer questions 1 – 8.

11 + 1 = 12

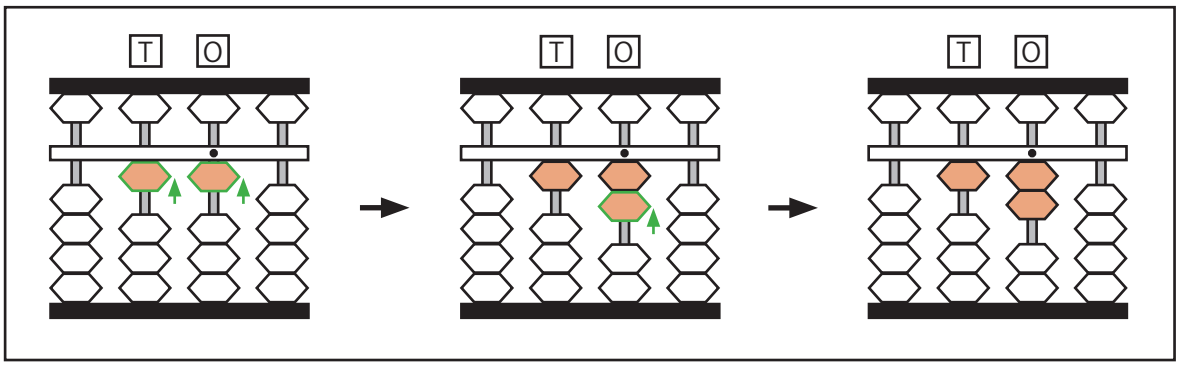

5 + 12 = 17

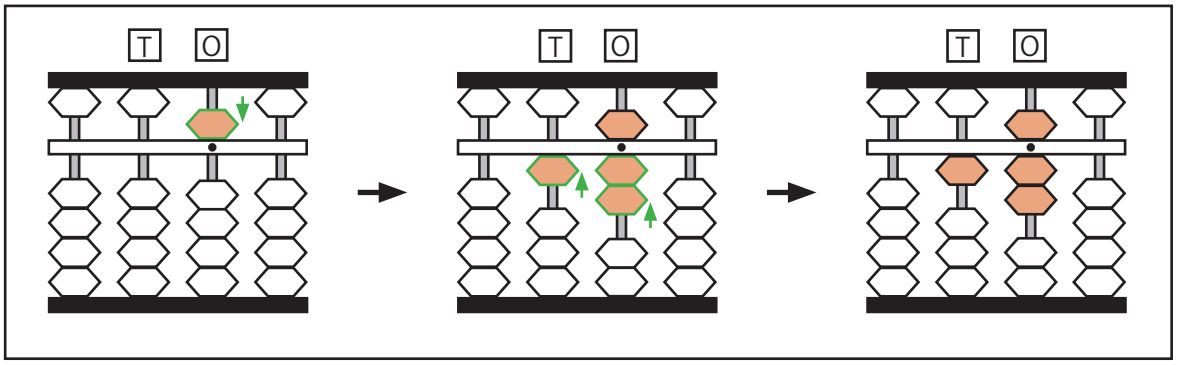

10 + 22 = 32

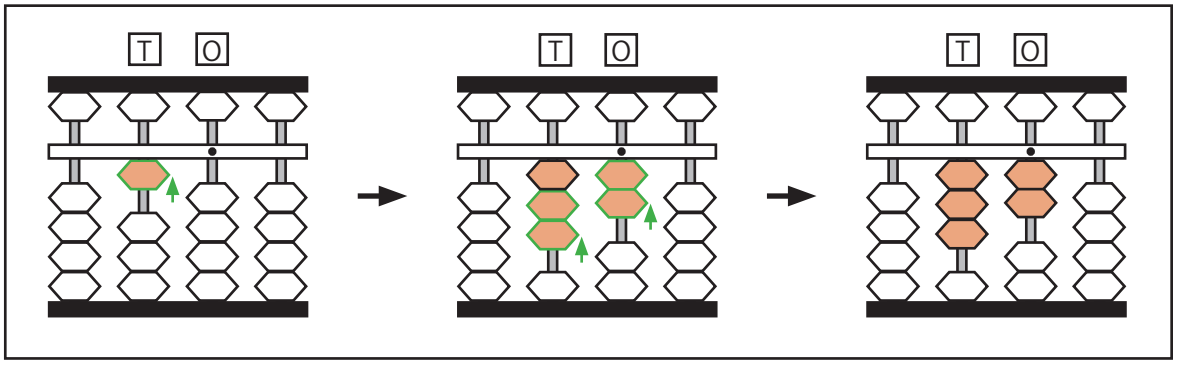

Your turn to try!

1) 7 + 31 =
2) 9 + 50 =
3) 40 + 42 =
4) 23 + 5 =
5) 13 + 6 =
6) 21 + 16 =
7) 60 + 34 =
8) 51 + 27 =

Soroban Practice 4b

Use your soroban to do the sum, then circle the soroban picture which shows the correct answer.

10 + 5 =

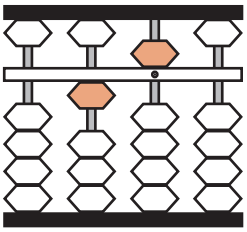
a

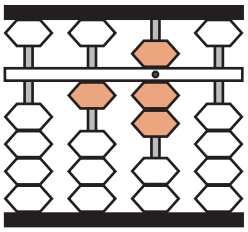
b

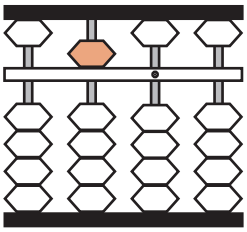
c

21 + 17 =

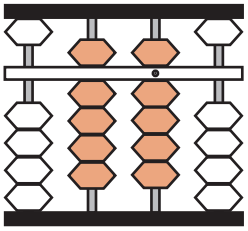
a

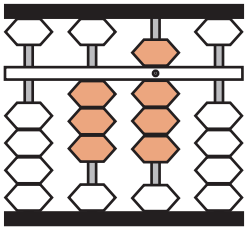
b

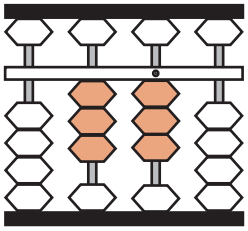
c

66 + 22 =

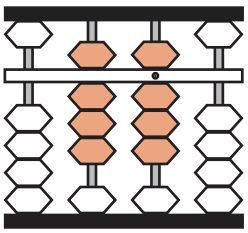
a

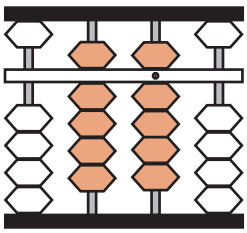
b

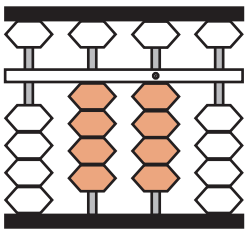
c

35 + 14 =

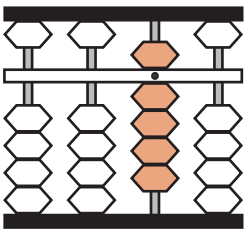
a

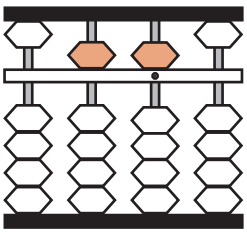
b

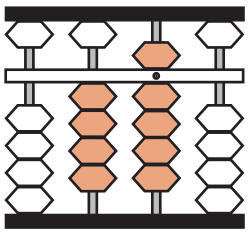
c

51 + 25 =

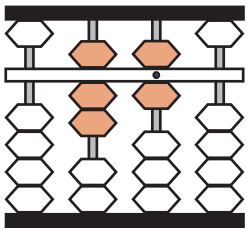
a

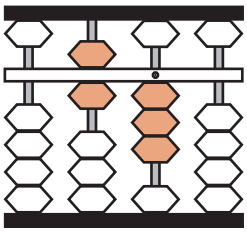
b

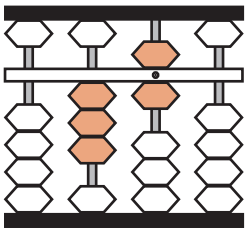
c