Soroban Practice 4c: Adding numbers above 100 (Tens + Hundreds)

Try the example sums on your own soroban. Do your answers match the soroban picture? Use your soroban to answer questions 1 – 8.

503 + 20 = 523

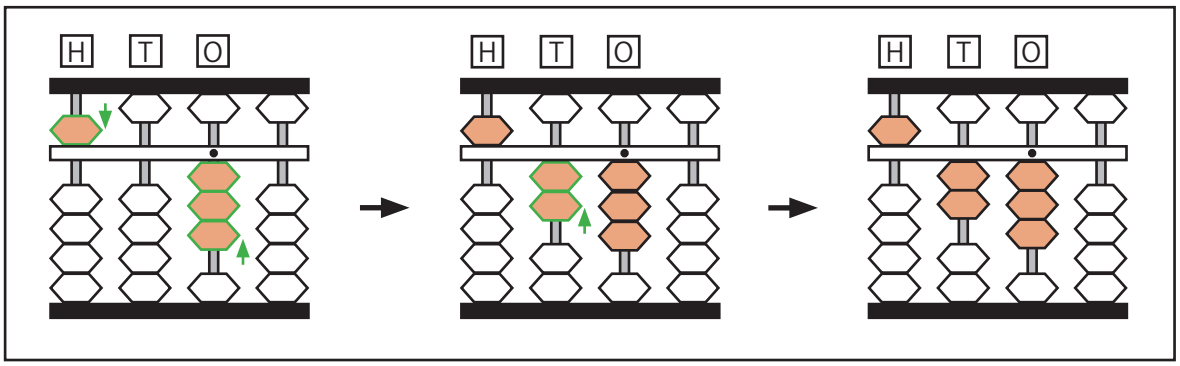

111 + 222 = 333

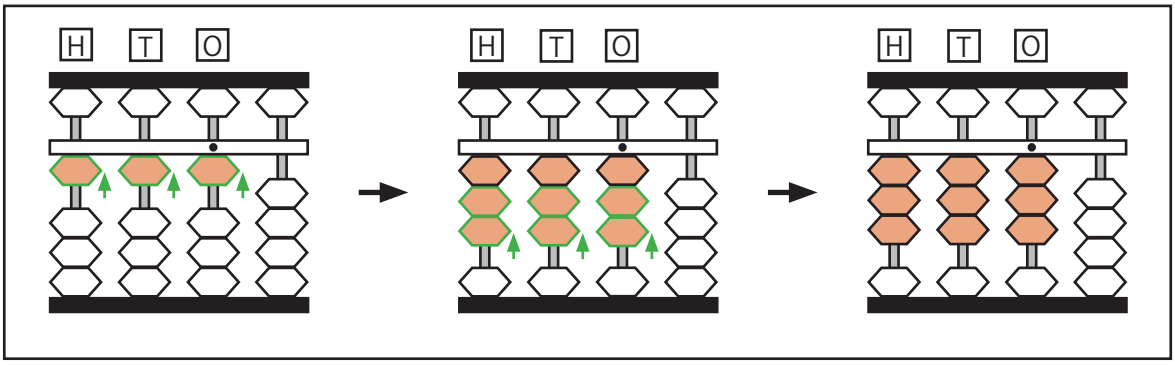

120 + 51 = 171

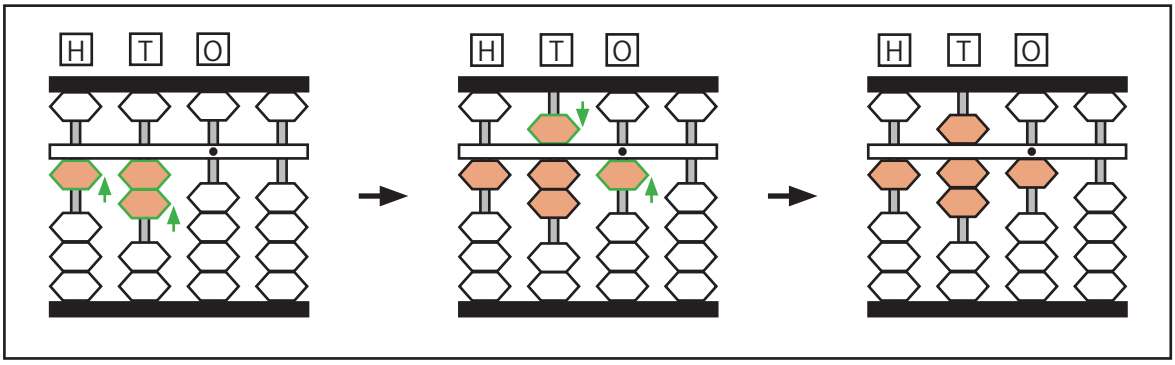

Your turn to try!

1) 850 + 19 = 869 2) 280 + 16 = 296 3) 760 + 24 = 784 4) 123 + 121 = 244

5) 304 + 130 = 430 6) 533 + 201 = 734 7) 407 + 21 = 734 8) 621 + 152 = 773

Soroban Practice 4c

Use your soroban to do the sum, then circle the soroban picture which shows the correct answer.

134 + 462 =

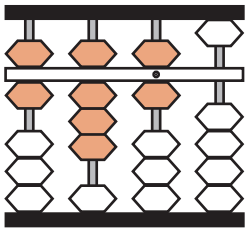

a

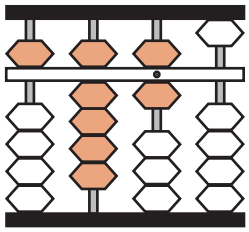

b

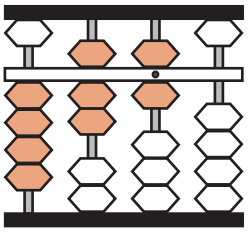

c

701 + 17 =

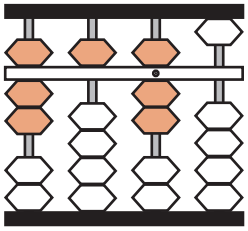

a

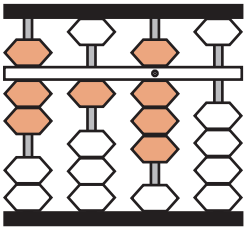

b

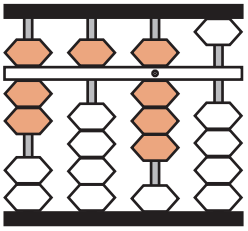

c

321 + 123 =

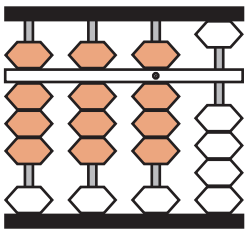

a

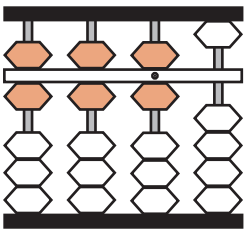

b

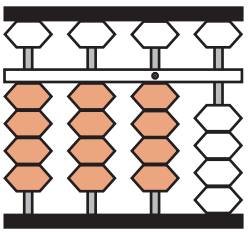

c

82 + 606 =

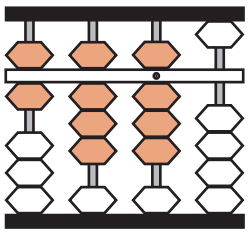

a

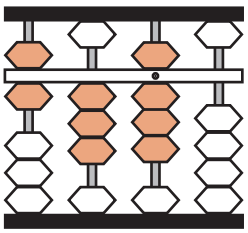

b

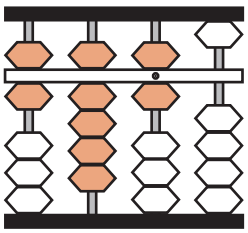

c

221 + 53 =

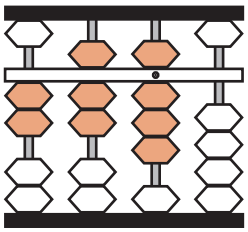

a

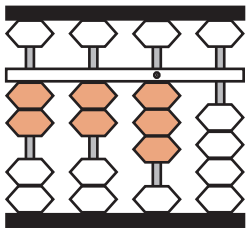

b

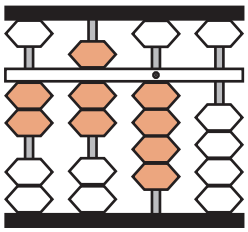

c