Soroban Practice 4a: Adding numbers 1 - 9 (Ones + Ones)

Try the example sums on your own soroban. Do your answers match the soroban picture? Use your soroban to answer questions 1 – 8.

1 + 2 = 3

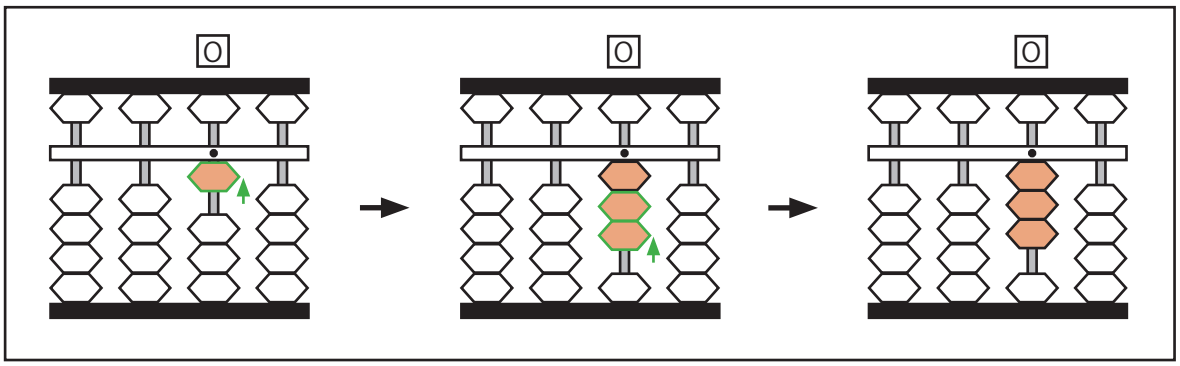

2 + 2 = 4

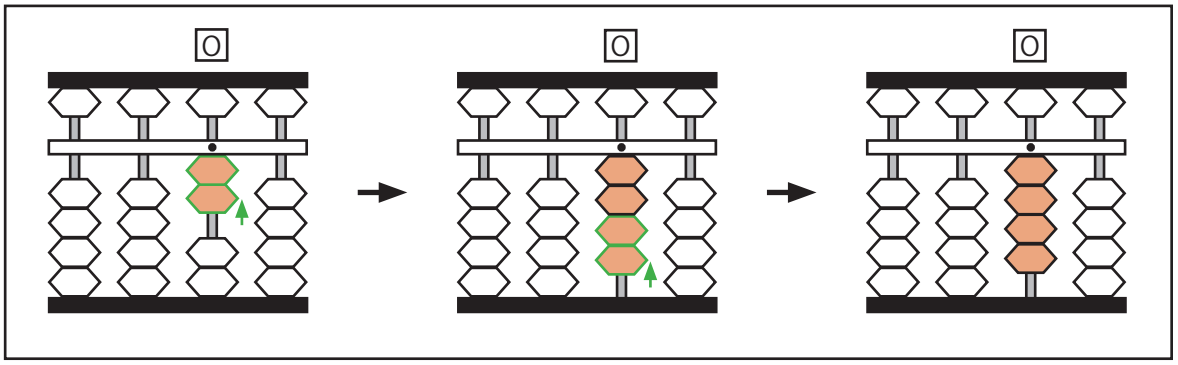

5 + 2 = 7

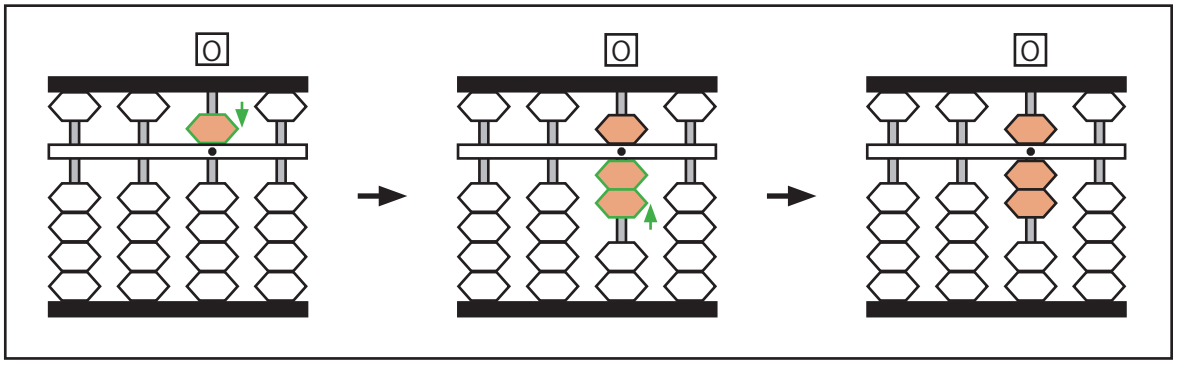

Your turn to try!

1) 2 + 1 = 3 2) 1 + 3 = 4 3) 2 + 7 = 9 4) 5 + 3 = 8

5) 5 + 4 = 9 6) 8 + 1 = 9 7) 1 + 6 = 7 9) 2 + 6 = 8

Soroban Practice 4a

Use your soroban to do the sum, then circle the soroban picture which shows the correct answer.

1 + 3 =

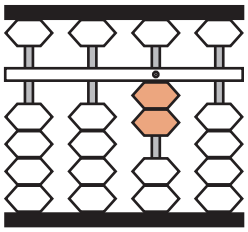

a

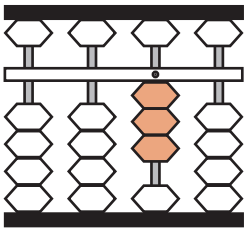

b

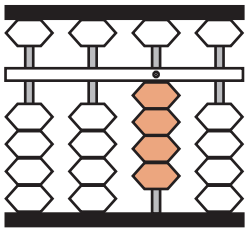

c

2 + 2 =

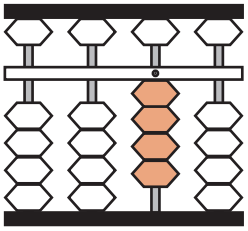

a

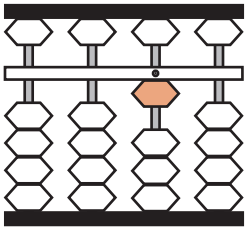

b

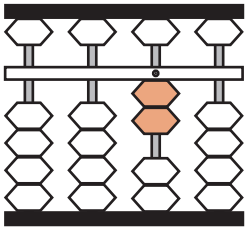

c

3 + 5 =

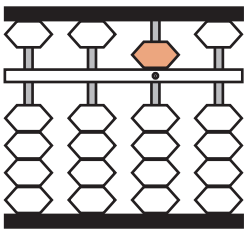

a

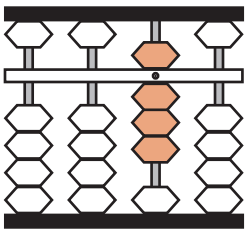

b

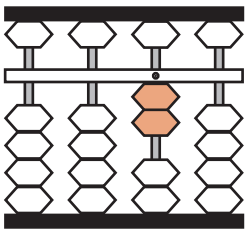

c

6 + 3 =

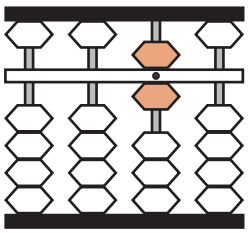

a

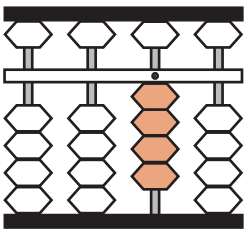

b

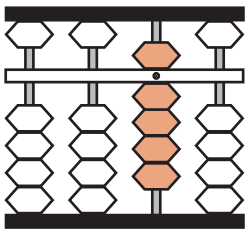

c

7 + 1 =

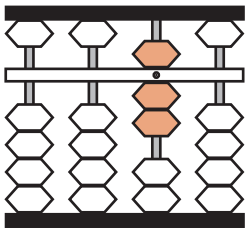

a

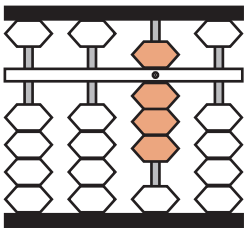

b

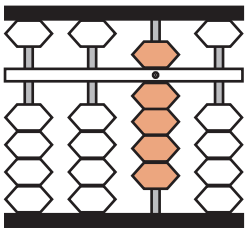

c