Soroban Practice 4a: Adding numbers 1 - 9 (Ones + Ones)

Try the example sums on your own soroban. Do your answers match the soroban picture? Use your soroban to answer questions 1 – 8.

1 + 2 = 3

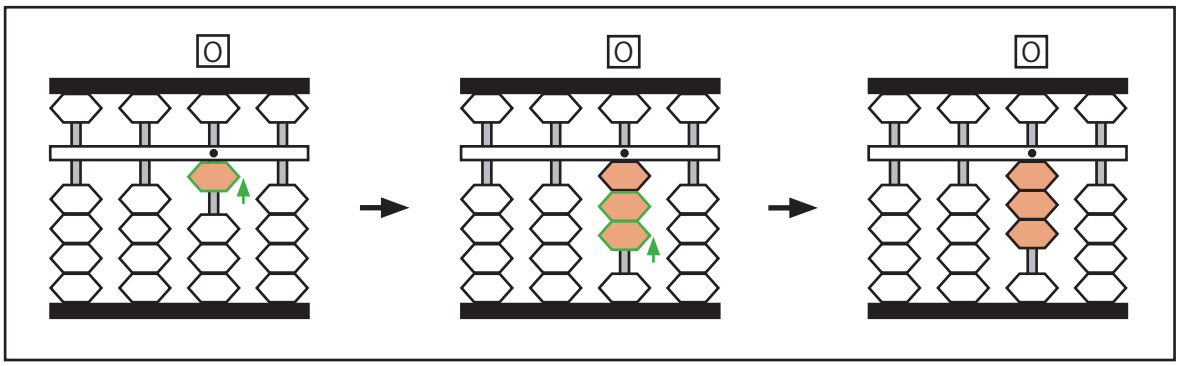

2 + 2 = 4

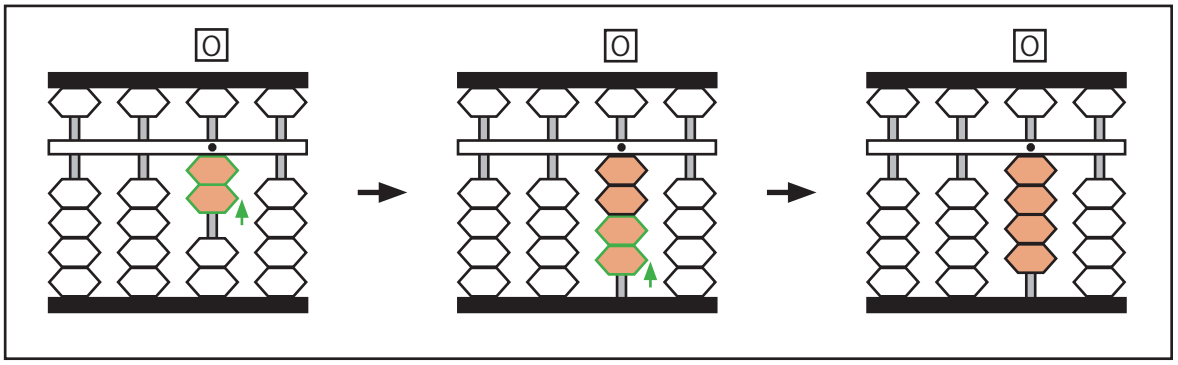

5 + 2 = 7

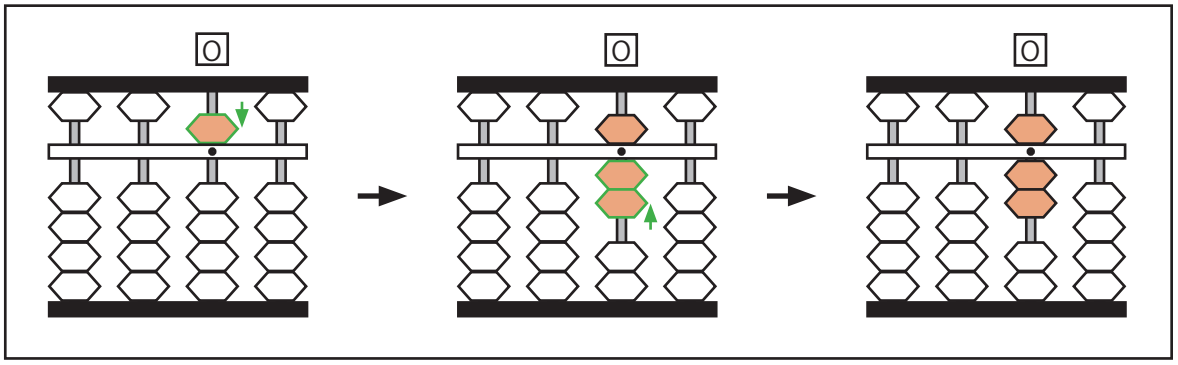

Your turn to try!

1) 2 + 1 = 2) 1 + 3 = 3) 2 + 7 = 4) 5 + 3 =

5) 5 + 4 = 6) 8 + 1 = 7) 1 + 6 = 9) 2 + 6 =

Soroban Practice 4a

Use your soroban to do the sum, then circle the soroban picture which shows the correct answer.

1 + 3 =

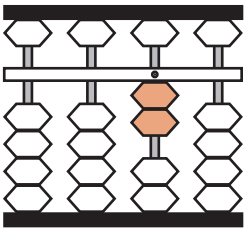
a

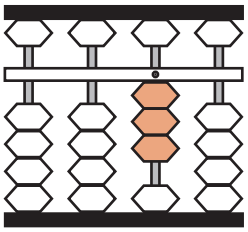
b

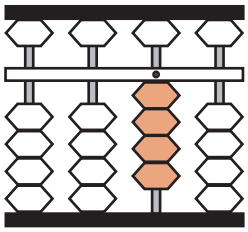
c

2 + 2 =

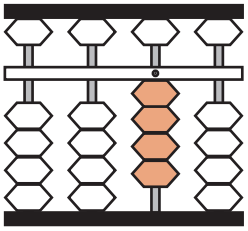
a

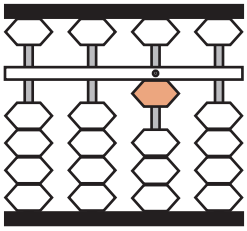
b

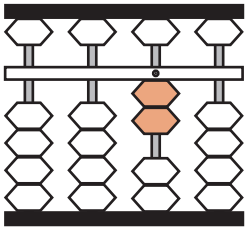
c

3 + 5 =

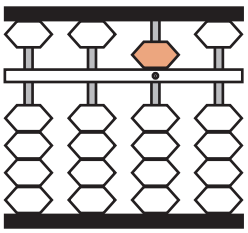
a

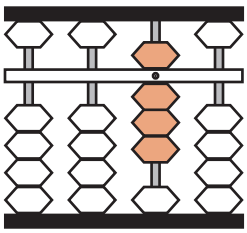
b

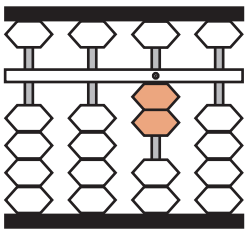
c

6 + 3 =

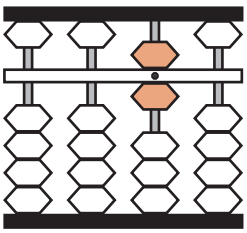
a

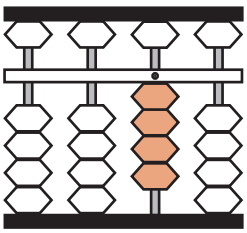
b

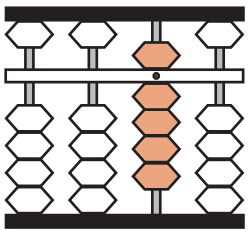
c

7 + 1 =

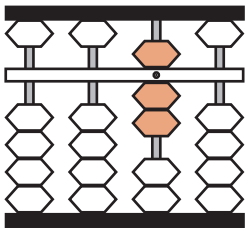
a

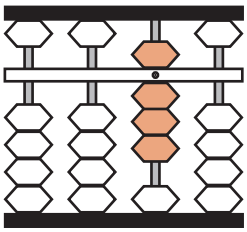
b

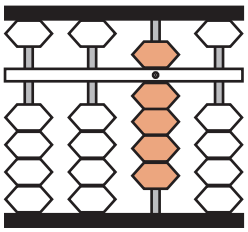
c